香港資優數學協會
HONG KONG GIFTED MATHEMATICS ASSOCIATION

第十三屆香港數學挑戰賽

The 13th Hong Kong Mathematics Challenge

幼稚園K3組 試題參考樣本

1.

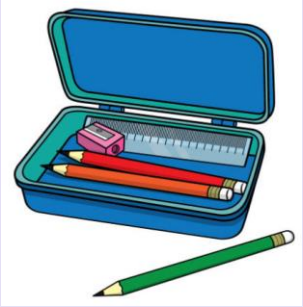

筆盒內共有多少支鉛筆？
How many pencils are placed inside the pencil case?

A. 1

B. 2

C. 3

D. 4

2.

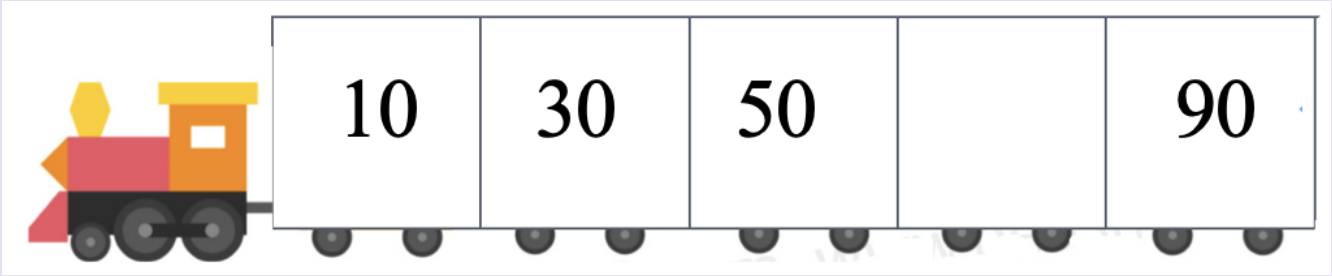

依規律，空格內應填甚麼數字？
What is the missing number？

A. 60

B. 70

C. 80

D. 100

3.

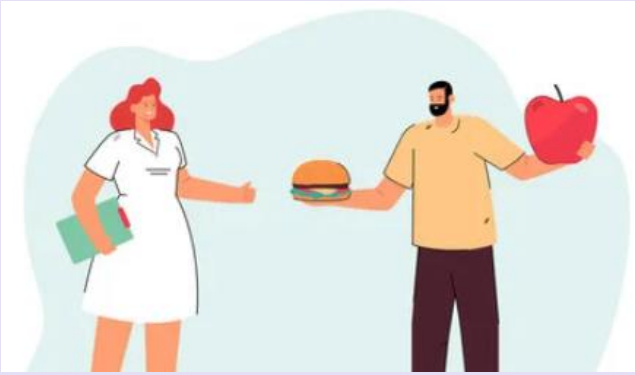

男人的左手拿着什麼東西？
What is the man holding in his left hand?

A. 文件夾 File

B. 漢堡包 Hamburger

C. 蘋果 Apple

D. 香蕉 Banana

4.

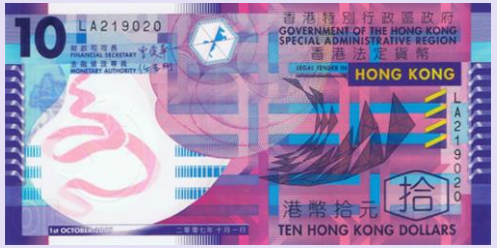

以下紙幣的幣值是？
What is the value of the following note?

A. 100元 100 dollars

B. 1元 1 dollar

C. 10元 10 dollars

D. 1角 10 cents

幼稚園K3組-試題參考樣本

答案

1. B

2. B

3. C

4. C